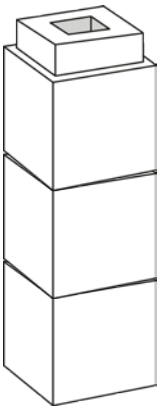

I Can Measure

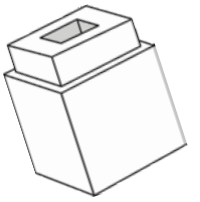

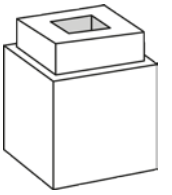

Name:

A booklet for nonstandard measurement practice

©www.thecurriculumcorner.com

Use snap cubes to measure the pencils.

How many cubes long is each pencil?

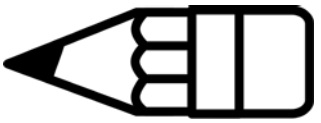

This pencil is ___ cubes long.

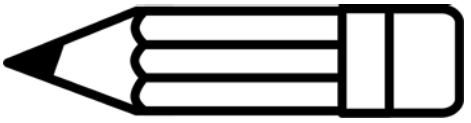

This pencil is ___ cubes long.

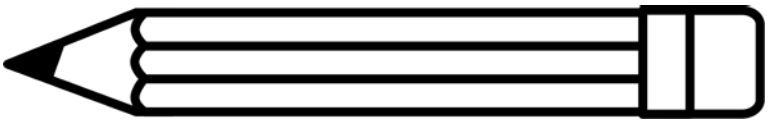

This pencil is ___ cubes long.

©www.thecurriculumcorner.com

Use snap cubes to measure the worms.

How many cubes long is each worm?

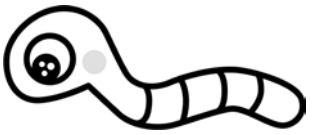

This worm is ___ cubes long.

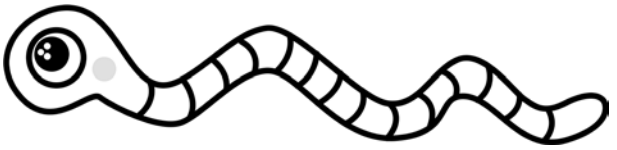

This worm is ___ cubes long.

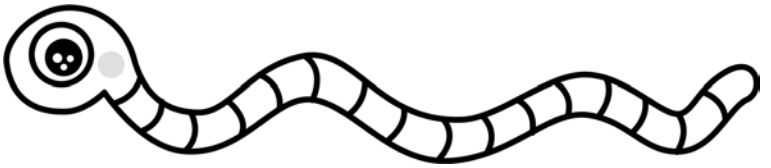

This worm is ___ cubes long.

©www.thecurriculumcorner.com

Use snap cubes to measure how tall the basket and apples are.

How many cubes tall is each basket with apples?

This basket is ___ cubes tall.

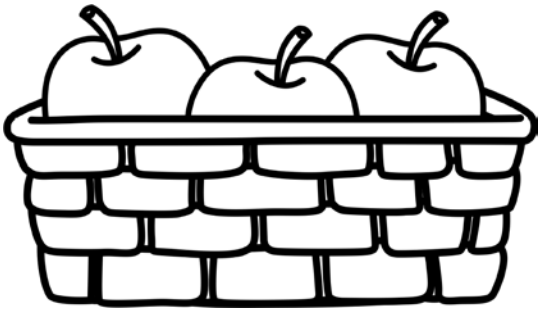

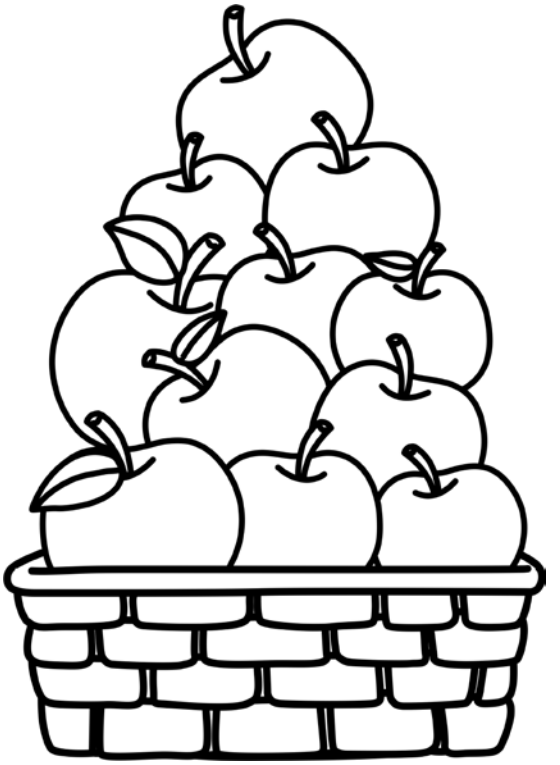

This basket is ___ cubes tall.

©www.thecurriculumcorner.com

Use snap cubes to measure the colored pencils.
How many cubes long is each colored pencil?

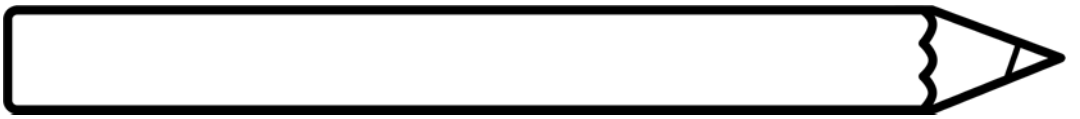

This colored pencil is ___ cubes long.

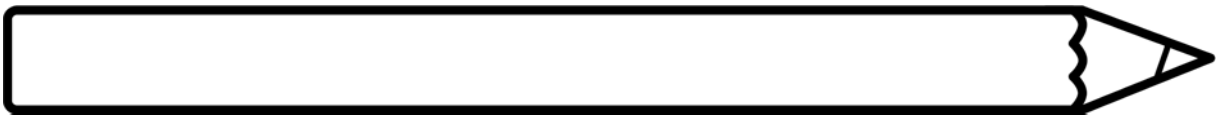

This colored pencil is ___ cubes long.

©www.thecurriculumcorner.com

Can you find something in the classroom that is 16 cubes long? Draw a picture to show what you found.

©www.thecurriculumcorner.com

Use snap cubes to measure how long each item is.

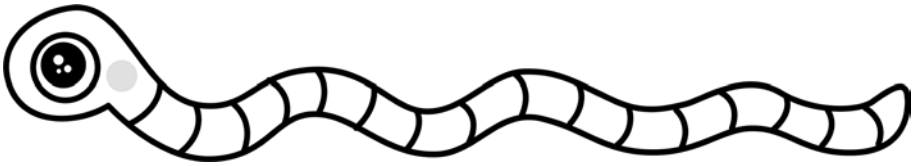

This worm is ___ cubes long.

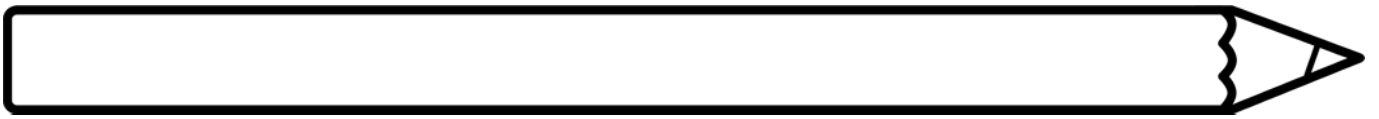

This colored pencil is ___ cubes long.

©www.thecurriculumcorner.com

Can you find something in the classroom that is 10 cubes long? Draw a picture to show what you found.

©www.thecurriculumcorner.com